# Year 5

## Multiplicative Fluency 3

## Week 7

## 24, 25, 54 and 56

Week 7
Day 1

CODE Maths Hub

# 24

## Where can you see?

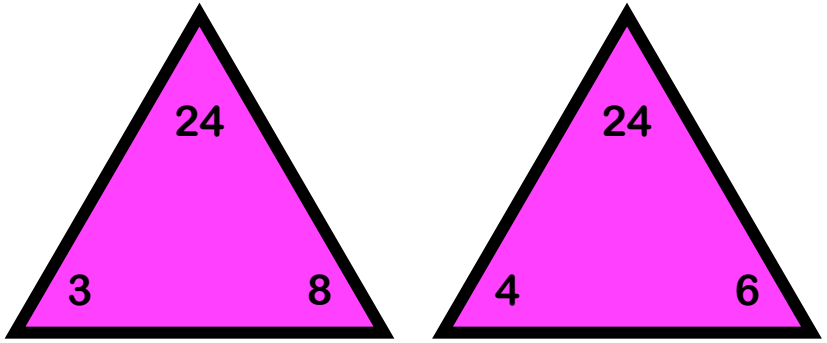

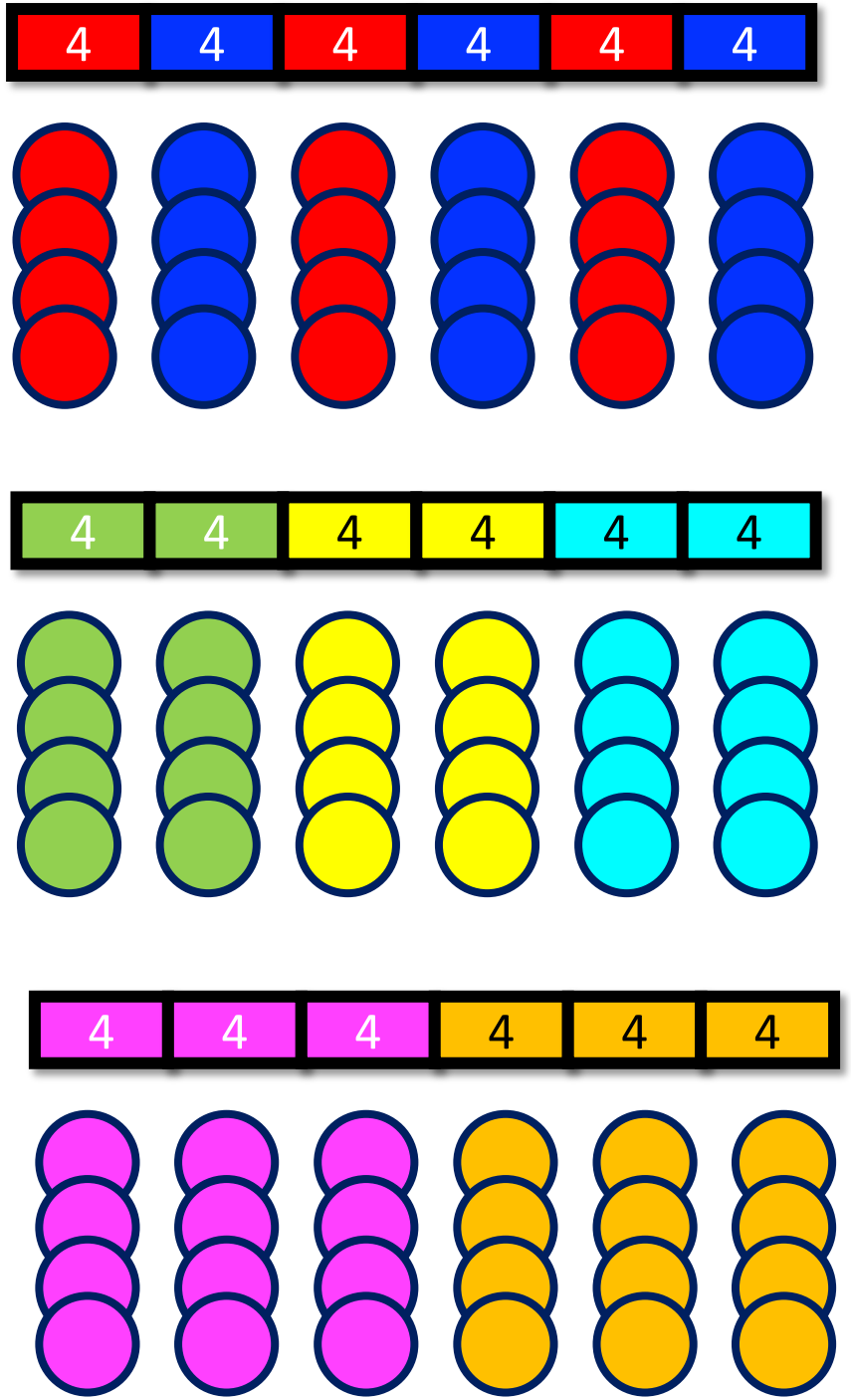

What other patterns could show equal groups in 24?

# 25

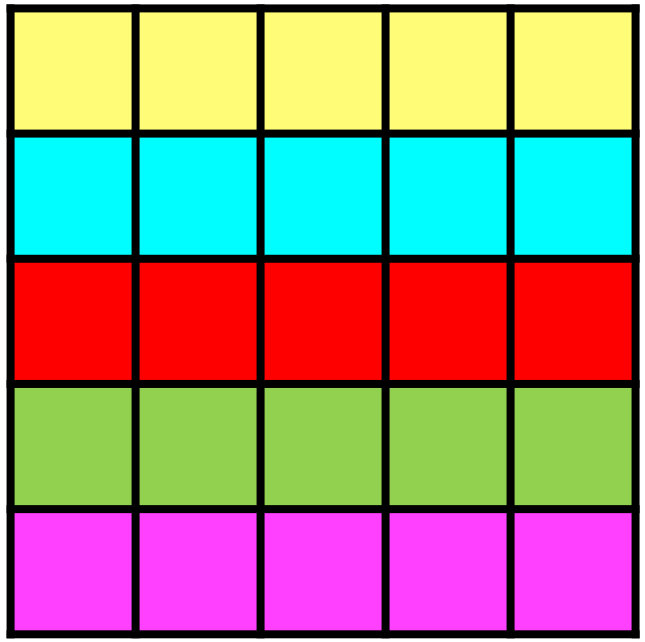

## Can you see?

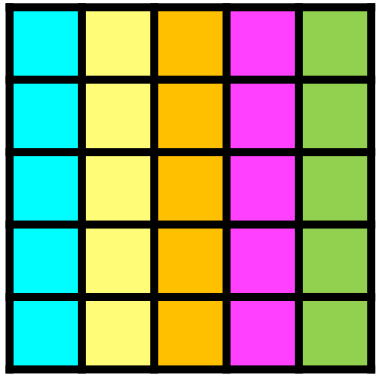

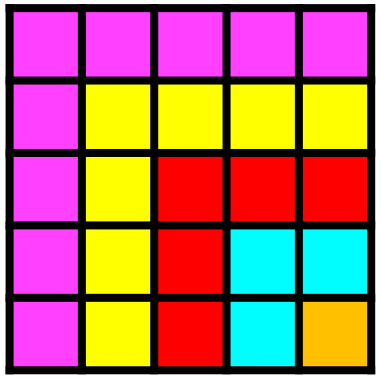

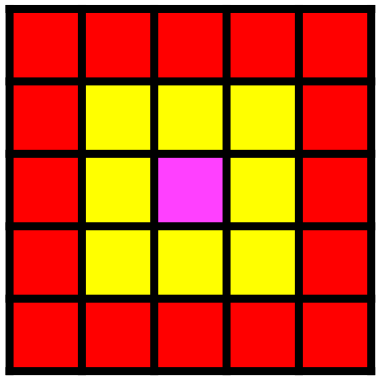

5 groups of 5

5 x 5

25÷5

25 has some hidden patterns!

Try colouring your own.

Week 7
Day 3

# 54

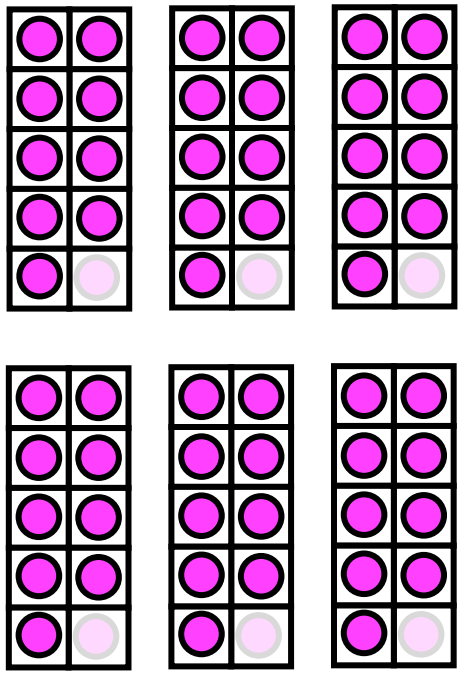

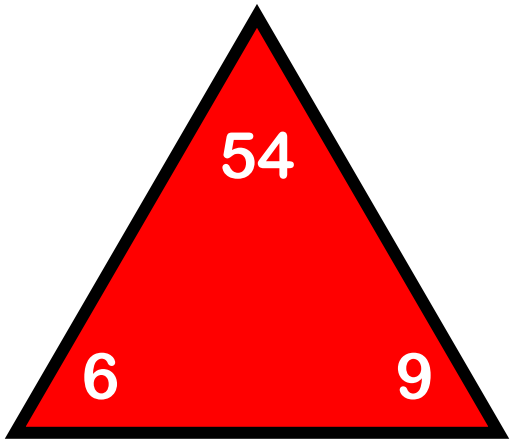

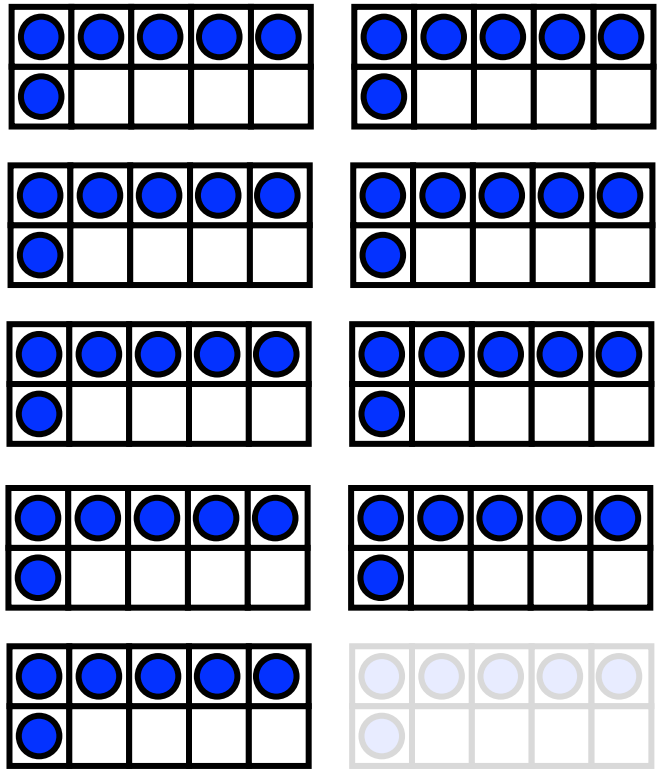

CODE Maths Hub

6 groups of 10
is 60
so
6 groups of 9
is …

Compare these two ways of thinking about 54.

What is the same, and what is different?

10 groups of 6
is 60
so
9 groups of 6
is …

# 56

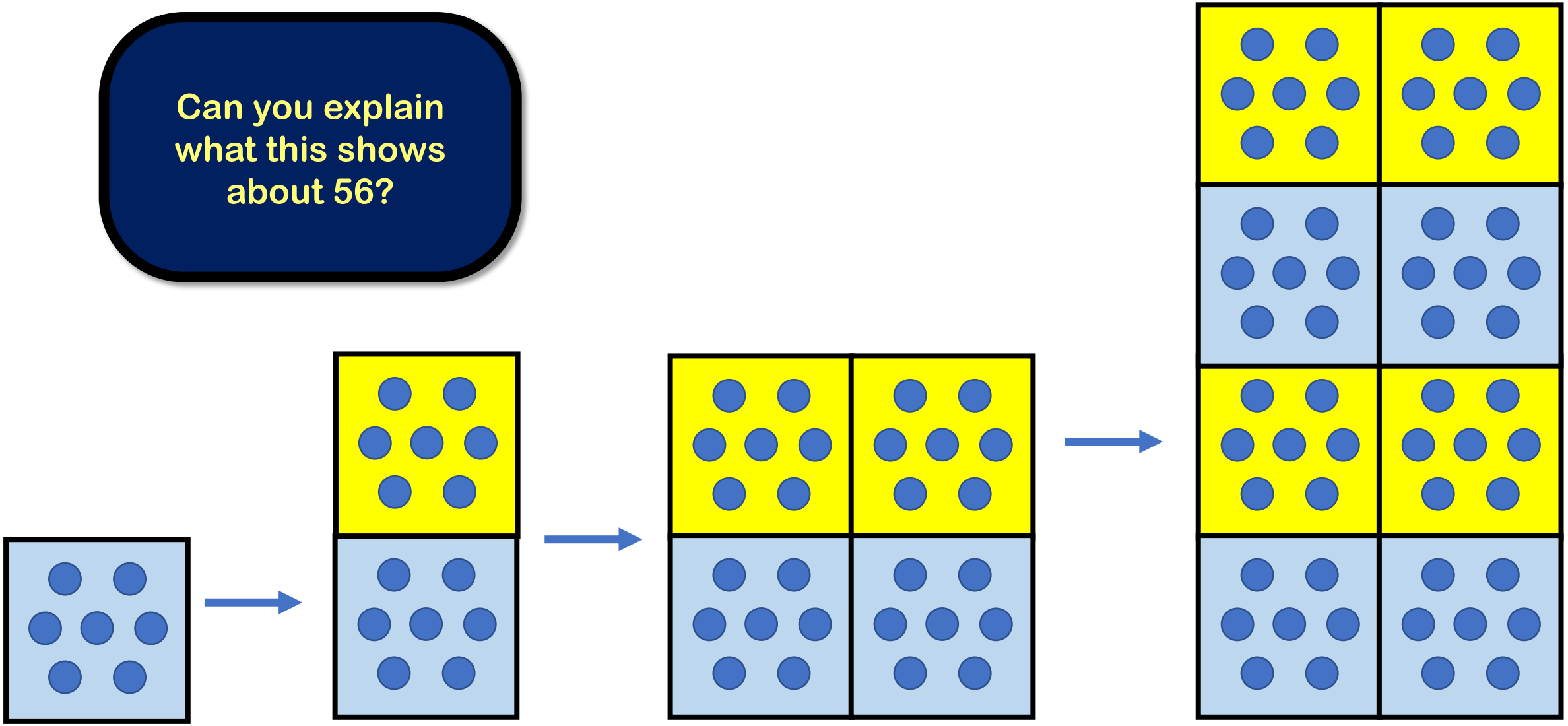

Can you explain what this shows about 56?

Week 7
Day 5

# 56 is the hardest fact to learn

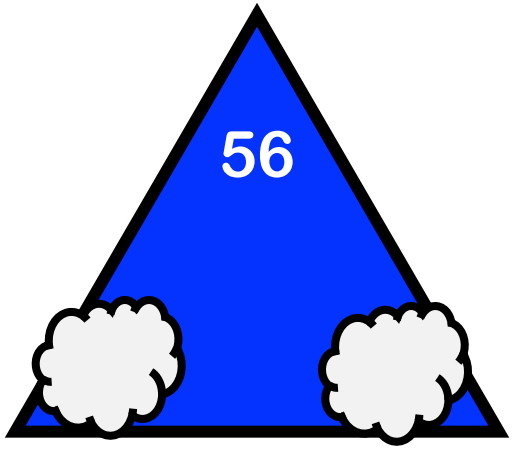

CODE Maths Hub

| S | S | M | T | W | Th | F |
|---|---|---|---|---|---|---|

56 is the number of days in ..... weeks.

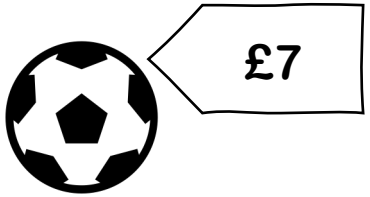


I have £56. I can buy ..... footballs

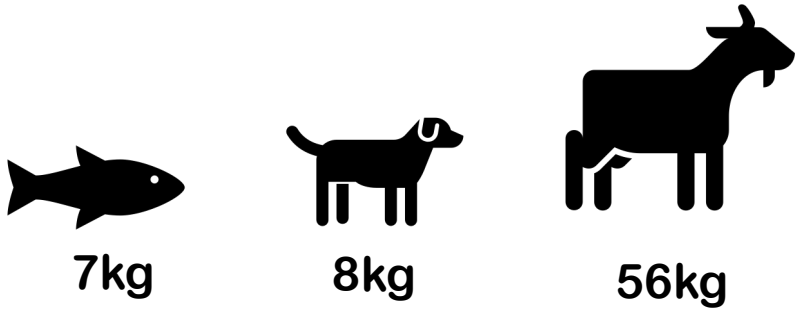


The goat is .... times heavier than the .....