Year 4

Multiplicative Fluency 2

Week 10

Review… 31 to 40

Week 10
Day 1

CODE Maths Hub

Which numbers?

1	2	3	4	5	6	7	8	9	10
11	12	13	14	15	16	17	18	19	20
21	22	23	24	25	26	27	28	29	30
31	32	33	34	35	36	37	38	39	40
41	42	43	44	45	46	47	48	49	50
51	52	53	54	55	56	57	58	59	60
61	62	63	64	65	66	67	68	69	70
71	72	73	74	75	76	77	78	79	80
81	82	83	84	85	86	87	88	89	90
91	92	93	94	95	96	97	98	99	100

Which numbers have you learned?

Which row can you remember the best?

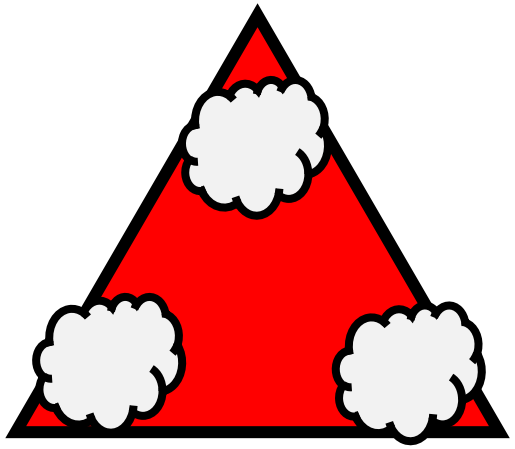

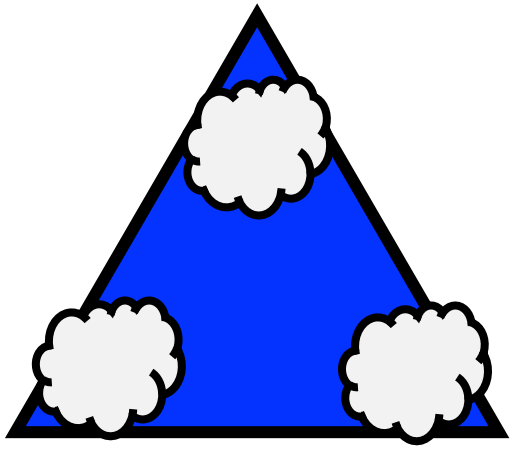

Can you remember the factors?

Which are you not sure about?

Week 10
Day 2

CODE Maths Hub

Numbers from 31 to 40

1	2	3	4	5	6	7	8	9	10
11	12	13	14	15	16	17	18	19	20
21	22	23	24	25	26	27	28	29	30
31	32	33	34	35	36	37	38	39	40
41	42	43	44	45	46	47	48	49	50
51	52	53	54	55	56	57	58	59	60
61	62	63	64	65	66	67	68	69	70
71	72	73	74	75	76	77	78	79	80
81	82	83	84	85	86	87	88	89	90
91	92	93	94	95	96	97	98	99	100

Which numbers have two factor triangles?

Which row can you remember the best?

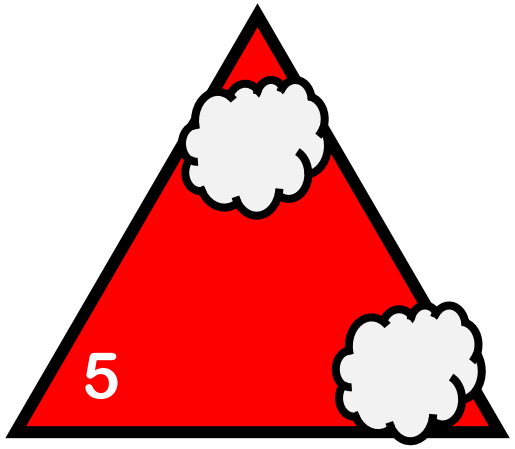

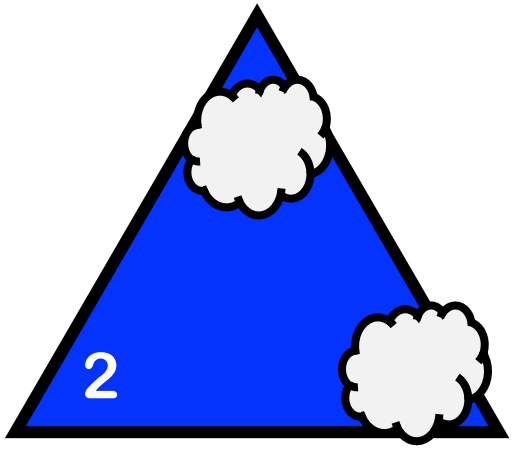

Which could these be?

Which could these NOT be?

Week 10
Day 3

CODE Maths Hub

35 and 40

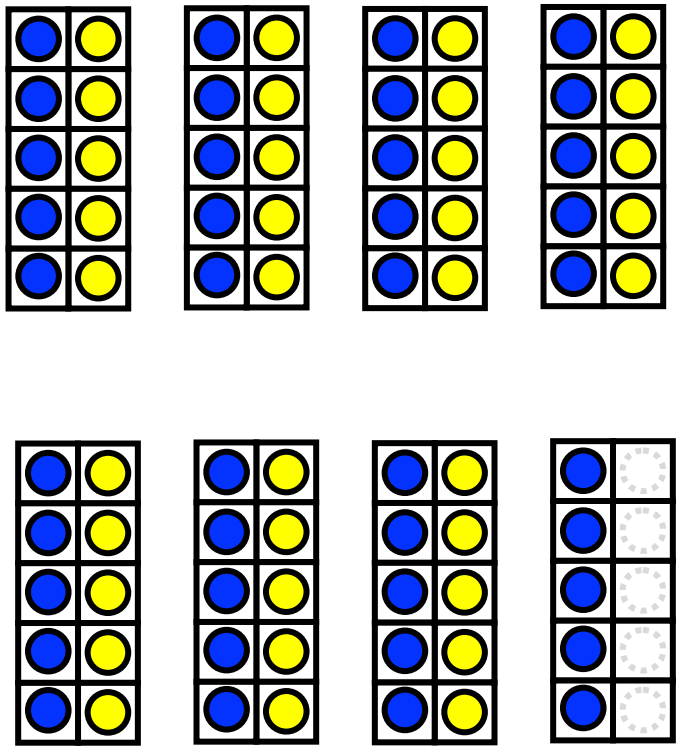

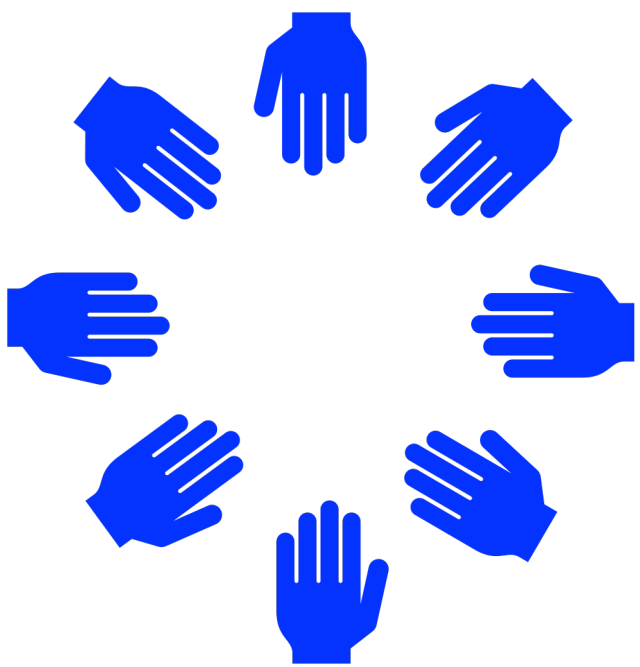

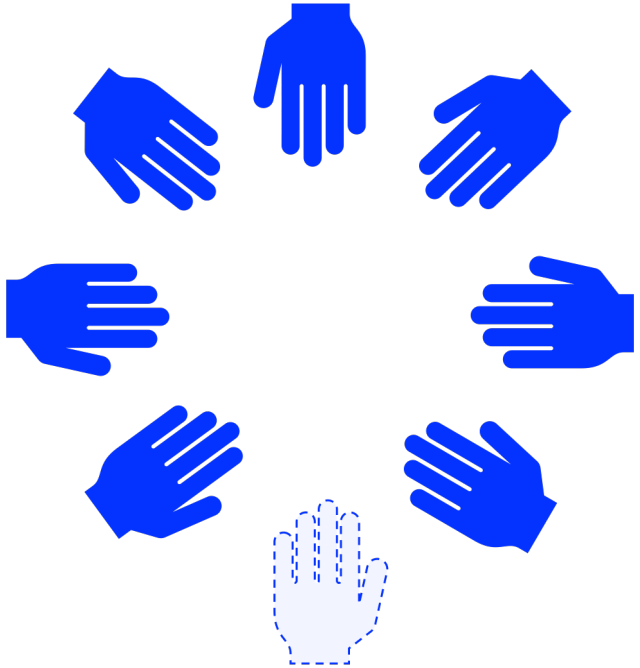

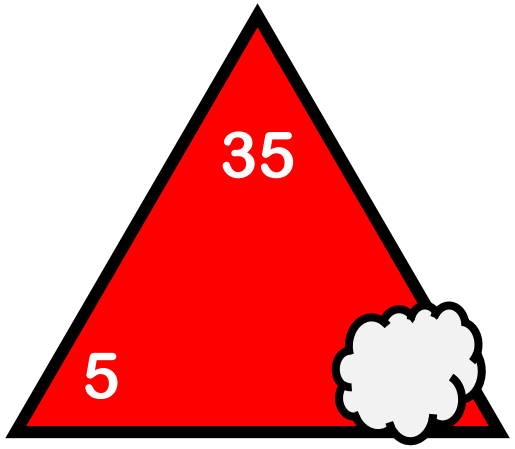

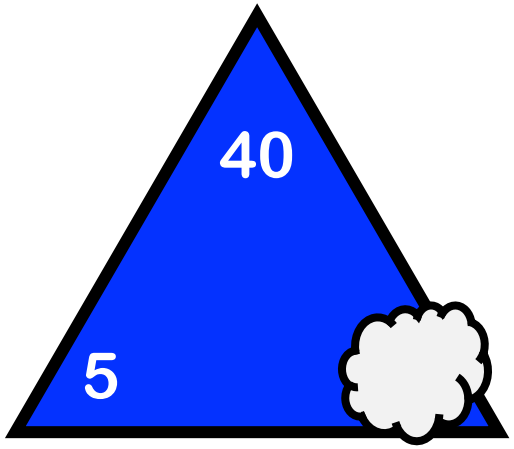

How are 35 and 40 related?

Say 2 multiplication and 2 division facts for each number

36

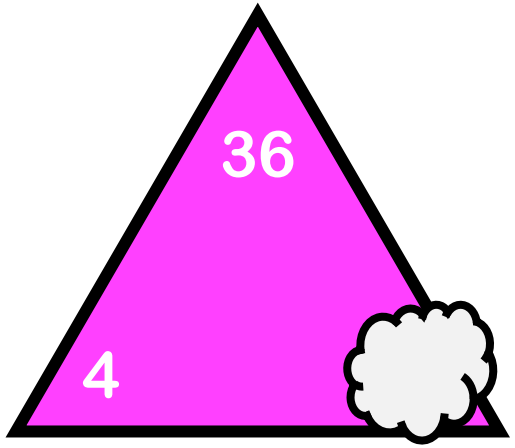

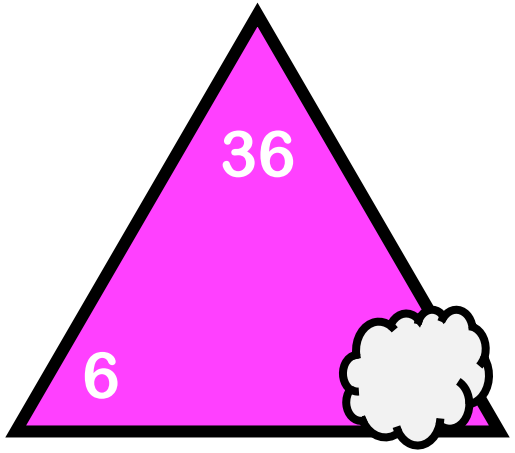

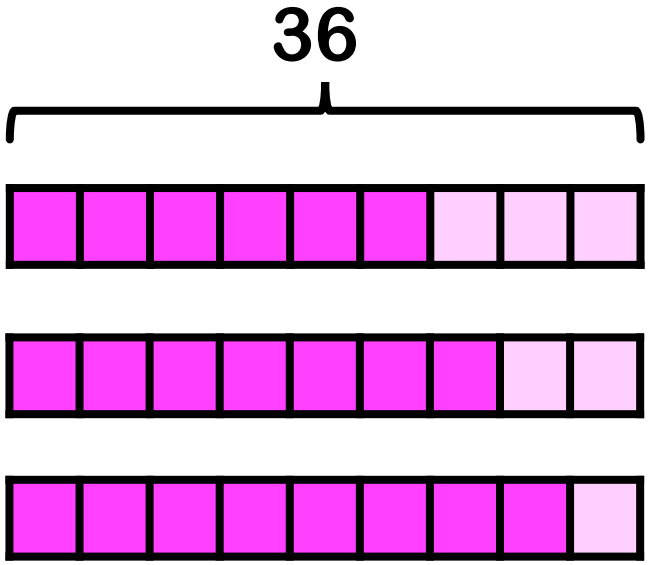

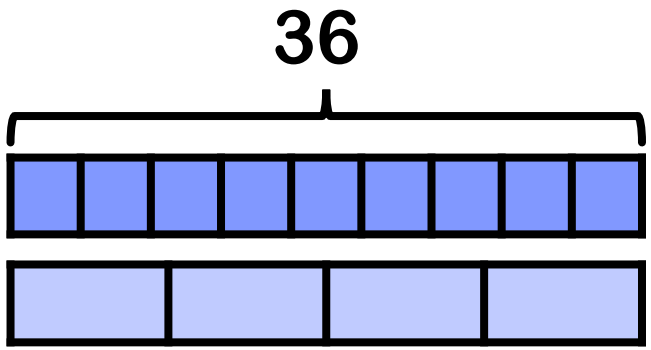

$\frac{1}{4}$ of 36 is ☐

$\frac{1}{6}$ of 36 is ☐

$\frac{1}{\square}$ of 36 is 9

$\frac{1}{\square}$ of 36 is 6

$\frac{6}{9}$ of 36 is ☐

$\frac{7}{9}$ of 36 is ☐

$\frac{8}{9}$ of 36 is ☐

Week 10
Day 5

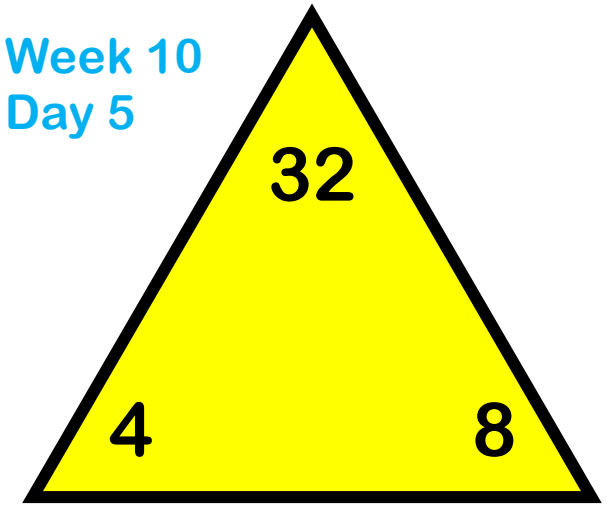

Key factors of 32

CODE Maths Hub

Complete this fact firework!

Can you add even more facts?

$4 \times 8 = 32$

400×8

40×8

4×80

$320 \div 4$

$320 \div 8$

$3200 \div 8$

$3200 \div 4$

4×800