Year 3

Multiplicative Fluency 1

Week 11

Review… 21 to 30.

Week 11
Day 1

CODE Maths Hub

Which numbers?

Which numbers have you learned in this row?

1	2	3	4	5	6	7	8	9	10
11	12	13	14	15	16	17	18	19	20
21	22	23	24	25	26	27	28	29	30
31	32	33	34	35	36	37	38	39	40
41	42	43	44	45	46	47	48	49	50

Which numbers have more than two facts?

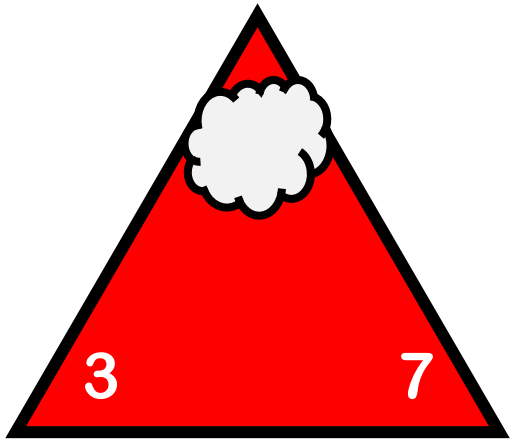

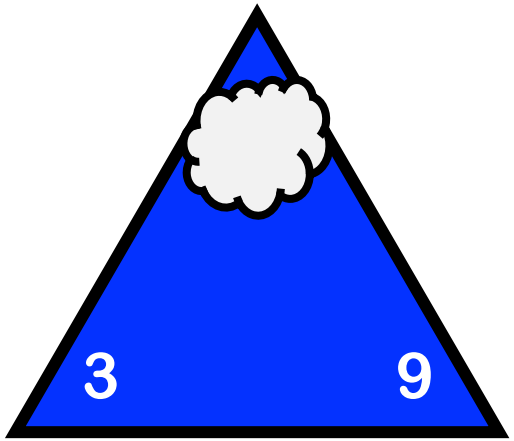

Can you remember the factors?

Which are you not sure about?

Week 11
Day 2

CODE Maths Hub

21	22	23	24	25	26	27	28	29	30

Which set of dice is the odd one out?

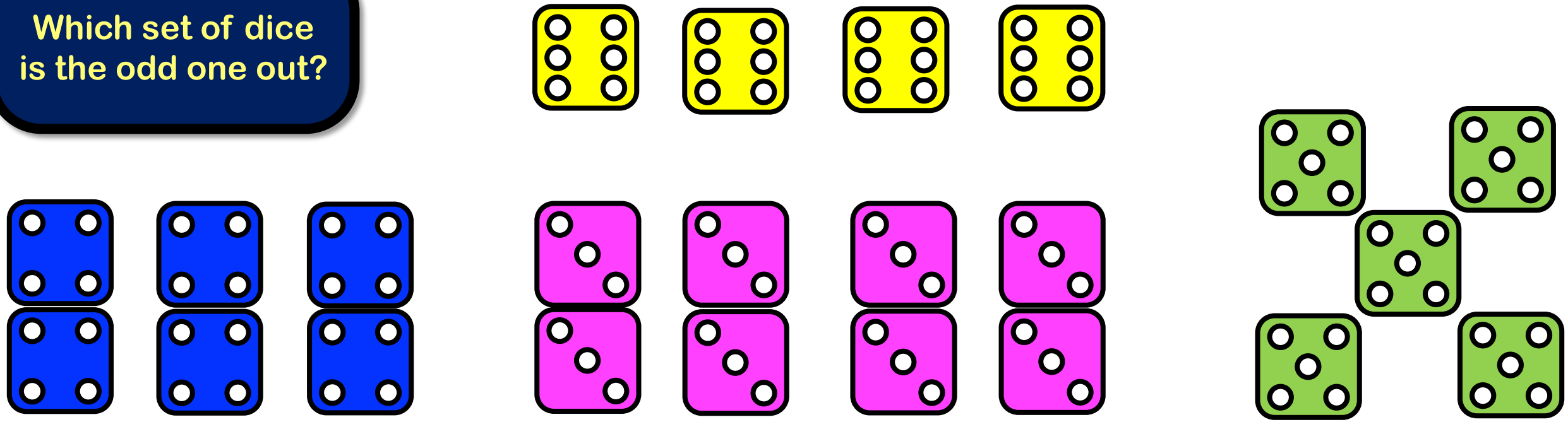

Complete the factor triangles for these diagrams

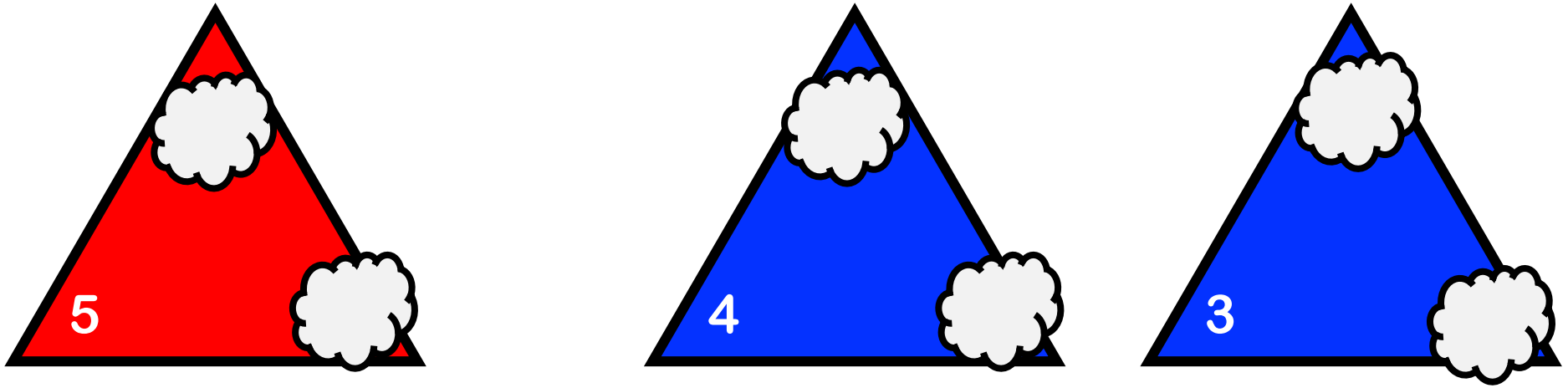

Week 11
Day 3

21	22	23	24	25	26	27	28	29	30

CODE Maths Hub

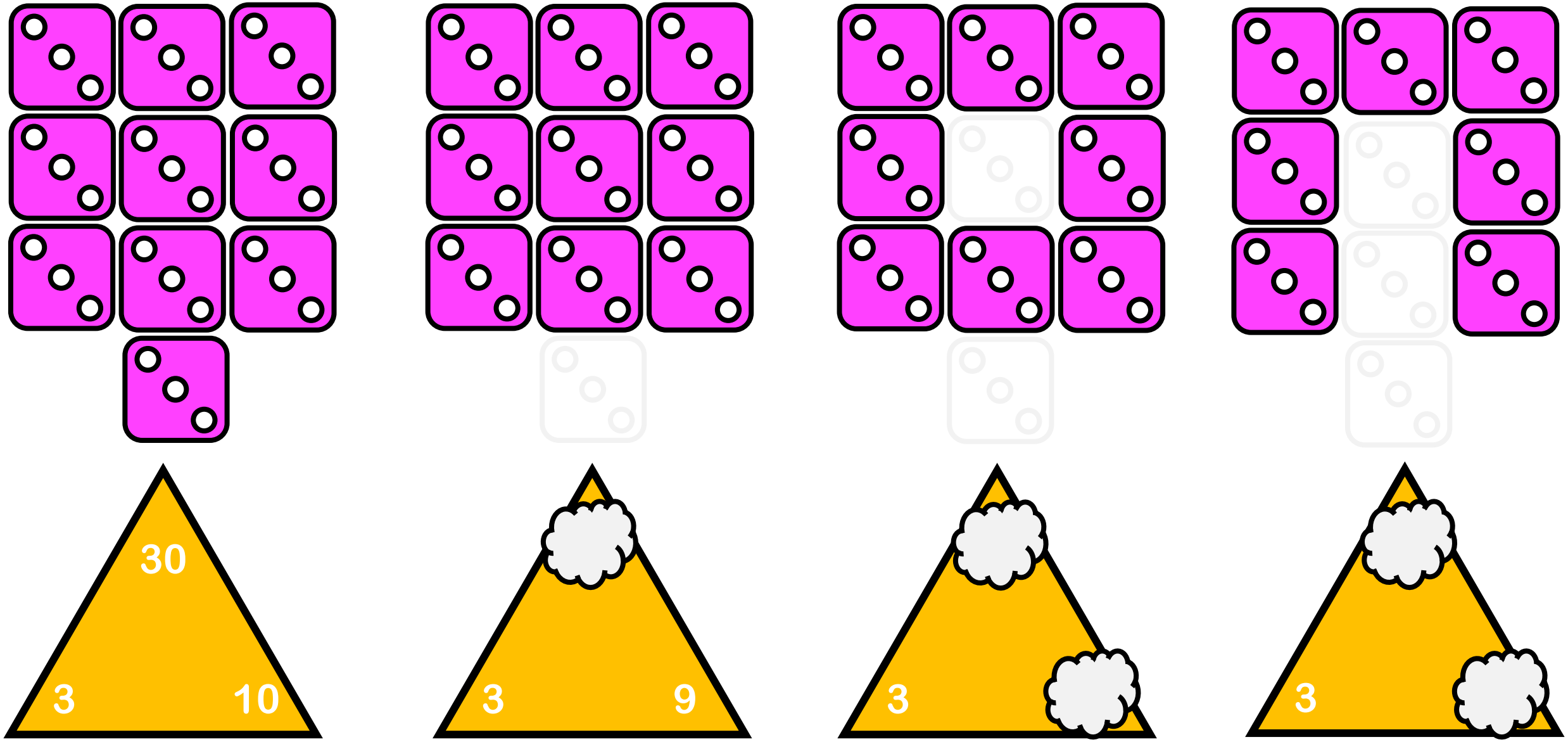

Week 11
Day 4

CODE Maths Hub

21	22	23	24	25	26	27	28	29	30

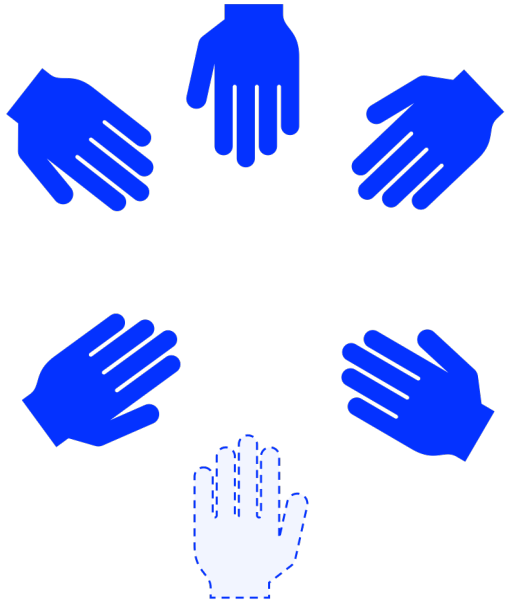

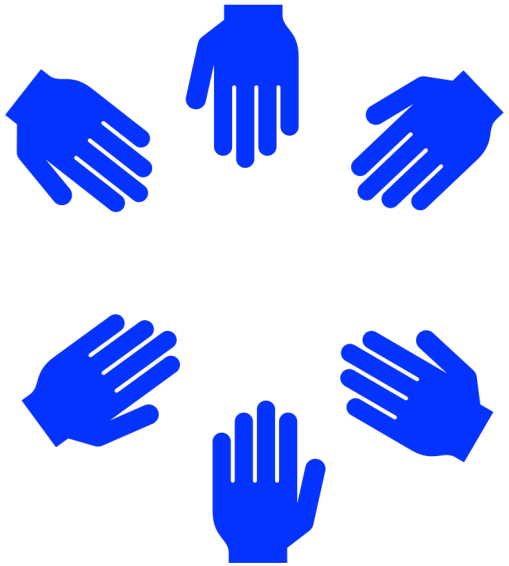

Write different multiplication facts for each

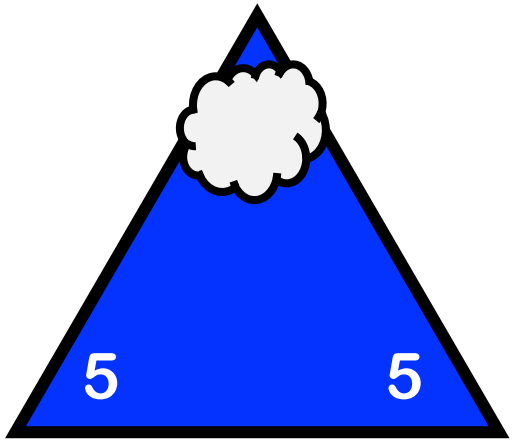

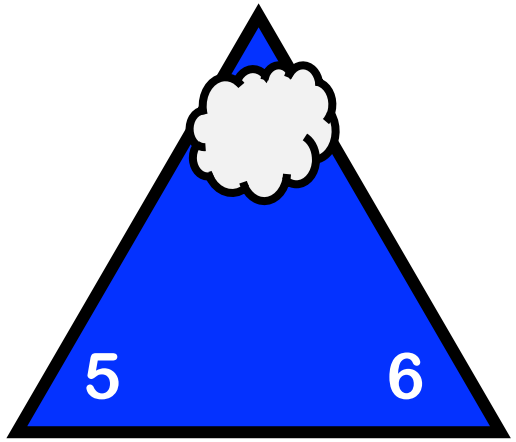

Write different division facts for each

Week 11
Day 5

CODE Maths Hub

21	22	23	24	25	26	27	28	29	30

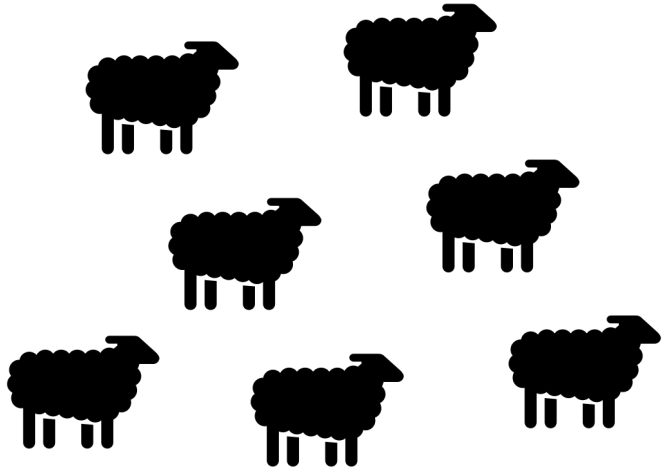

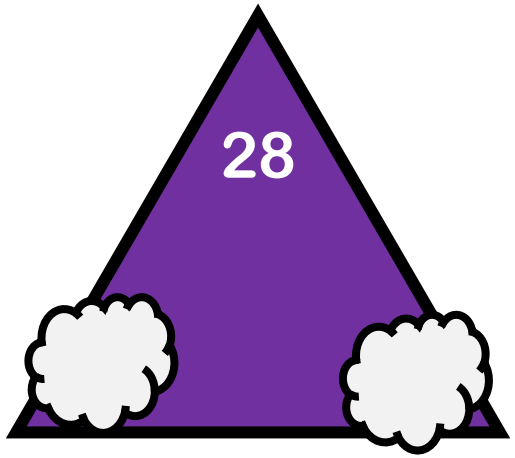

What is the same?

What is different?

S	S	M	T	W	Th	F
S	S	M	T	W	Th	F
S	S	M	T	W	Th	F
S	S	M	T	W	Th	F