# Year 1

## Additive Fluency 1

## Week 11

## 7 and 8

Week 11
Day 1

# 8 is 1 more than…

CODE Maths Hub

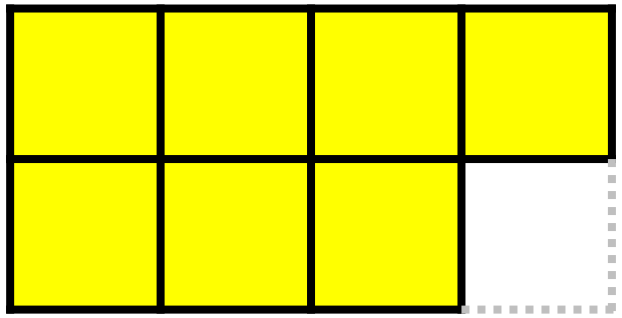

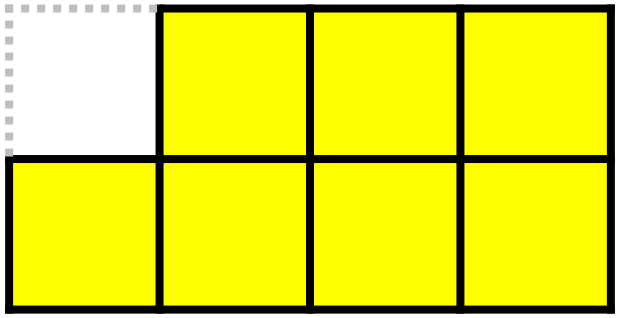

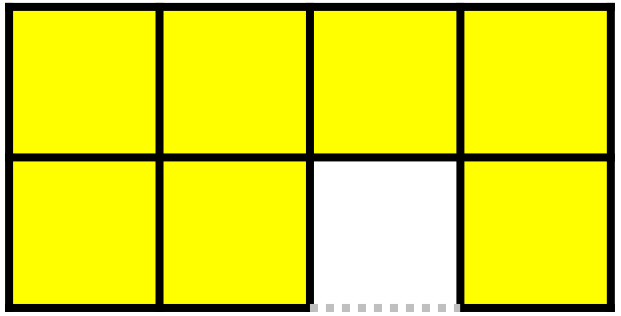

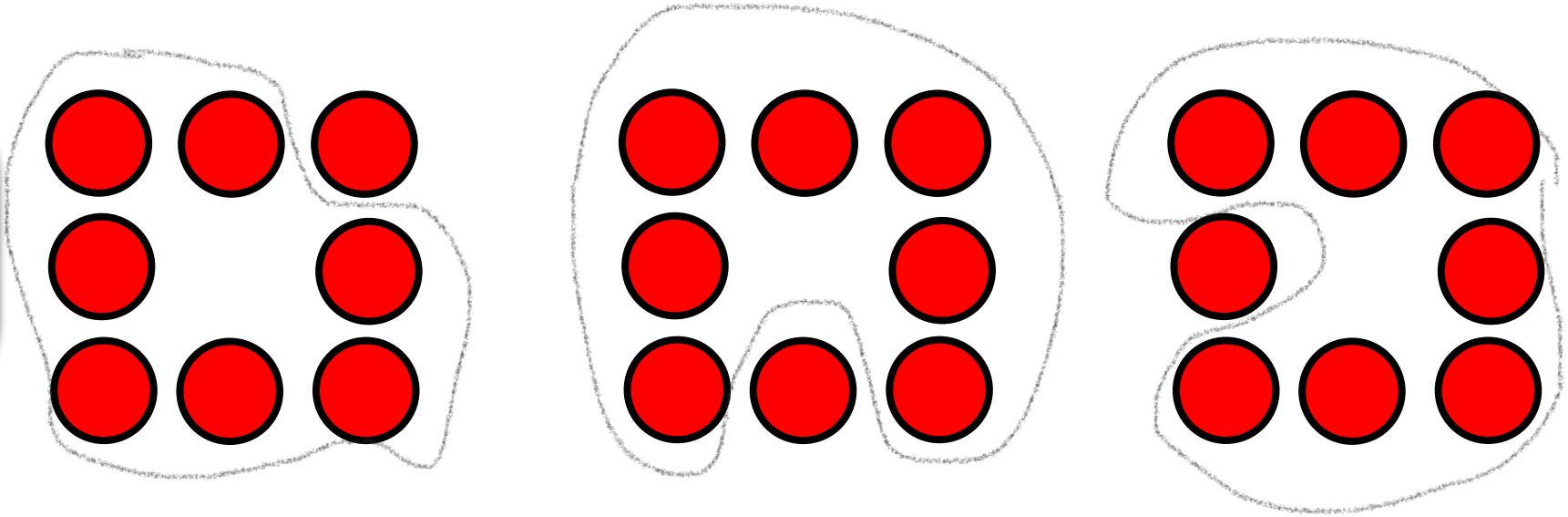

Put 8 objects in a pattern.

Put a loop around 7.

Try different ways.

Week 11
Day 2

# Number friends

CODE Maths Hub

Find 8. Then find 7.

Find 18. Then find 17.

Find 58. Where is 57?

| | | | | | | | | | |
|---|---|---|---|---|---|---|---|---|---|
| 1 | 2 | 3 | 4 | 5 | 6 | 7 | 8 | 9 | 10 |
| 11 | 12 | 13 | 14 | 15 | 16 | 17 | 18 | 19 | 20 |
| 21 | 22 | 23 | 24 | 25 | 26 | 27 | 28 | 29 | 30 |
| 31 | 32 | 33 | 34 | 35 | 36 | 37 | 38 | 39 | 40 |
| 41 | 42 | 43 | 44 | 45 | 46 | 47 | 48 | 49 | 50 |
| 51 | 52 | 53 | 54 | 55 | 56 | 57 | 58 | 59 | 60 |
| 61 | 62 | 63 | 64 | 65 | 66 | 67 | 68 | 69 | 70 |
| 71 | 72 | 73 | 74 | 75 | 76 | 77 | 78 | 79 | 80 |
| 81 | 82 | 83 | 84 | 85 | 86 | 87 | 88 | 89 | 90 |
| 91 | 92 | 93 | 94 | 95 | 96 | 97 | 98 | 99 | 100 |

Jump from 0 to 8.
Count as you go.

What patterns can you make?

0 1 2 3 4 5 6 7 8

# Find 7 and 8 on a number line

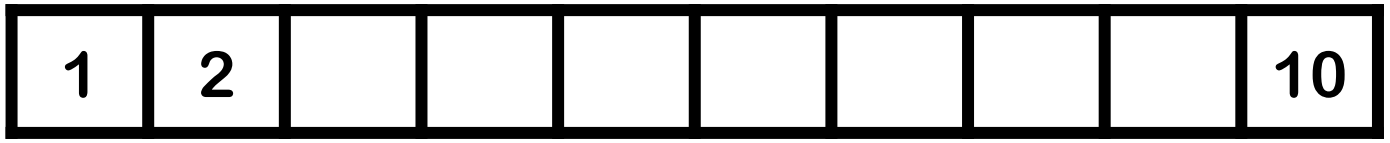

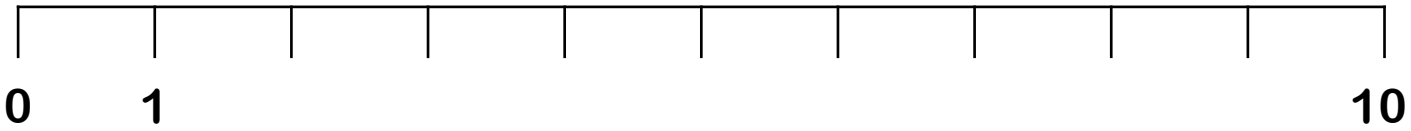

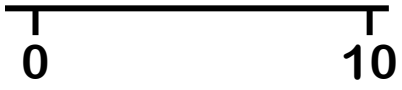

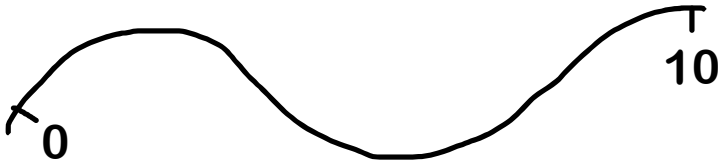

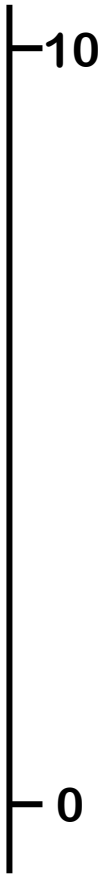

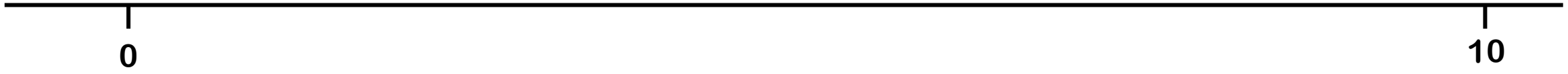

Show 7 and 8 on different number lines

Do you need to count from the start?

# Parts of 7. Parts of 8

Play a game

Show 7 on two hands.

Turn it into 8!

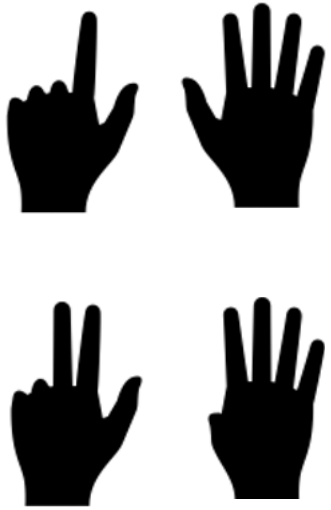

? +

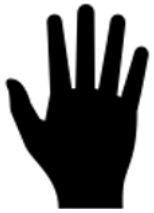

? +

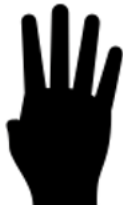

I will call these finger facts!

I will learn these facts for 7 and for 8

Week 11
Day 5

# Number stories

CODE Maths Hub

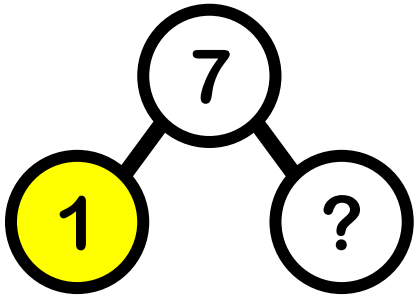


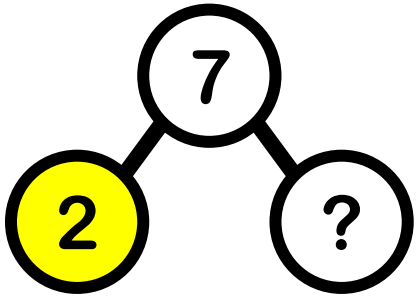


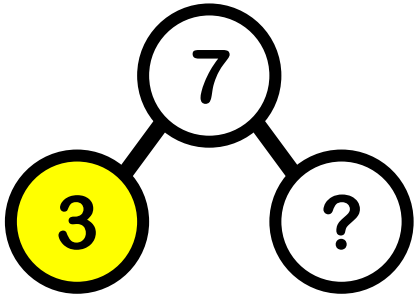


I started with 1 .....
I got 6 more .....
Now I have ...

You have 8 ....
I have 3 ....
You have .... more than me

There are 7 lights.
4 are on.
.... are off.

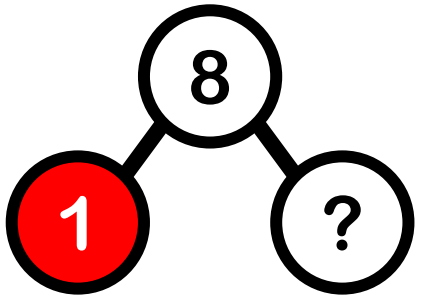

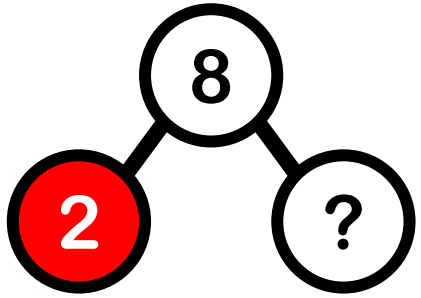

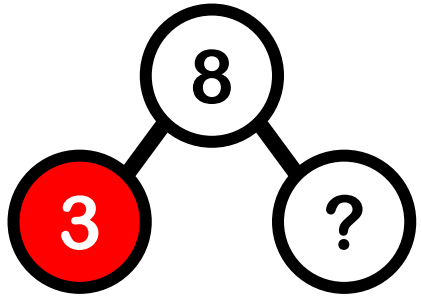

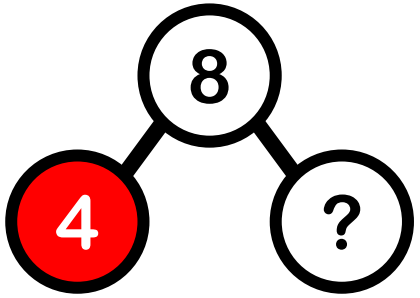

Tell a story for each fact